Name _____ Date _____

Trace to show 2 ways to make each shape. How many shapes did you use?

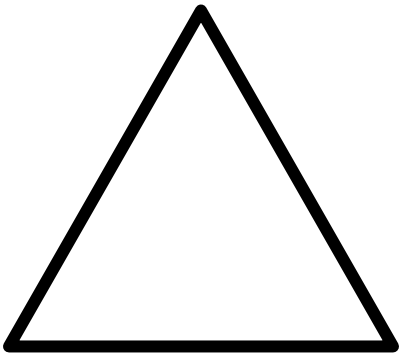

I used 3 shapes.

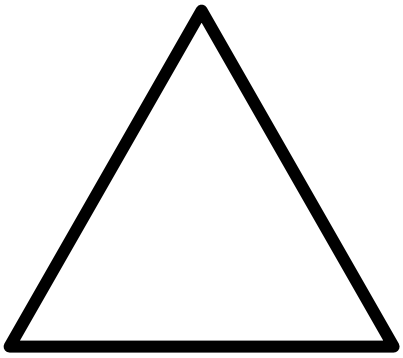

I used ____ shapes.

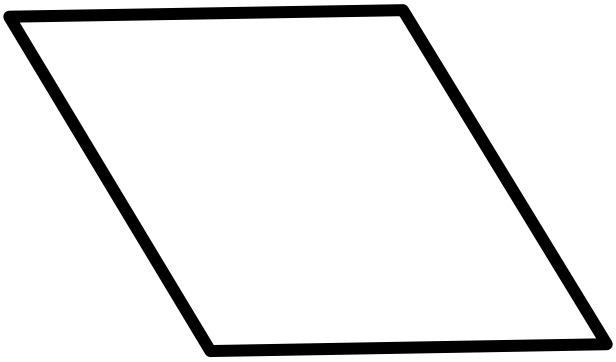

I used ____ shapes.

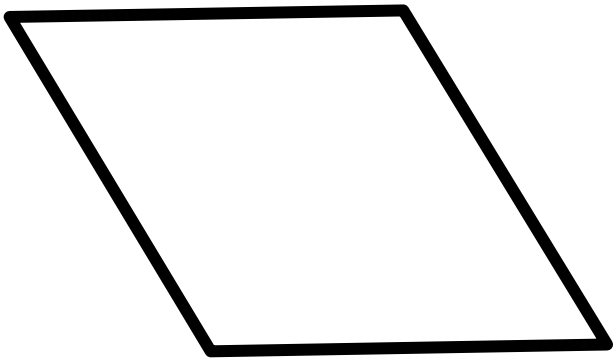

I used ____ shapes.

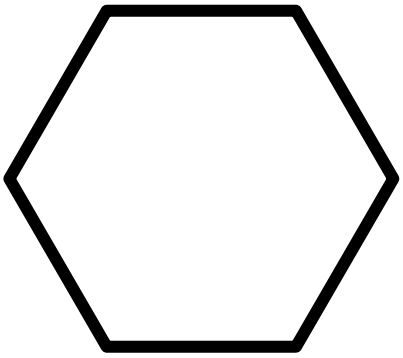

I used ____ shapes.

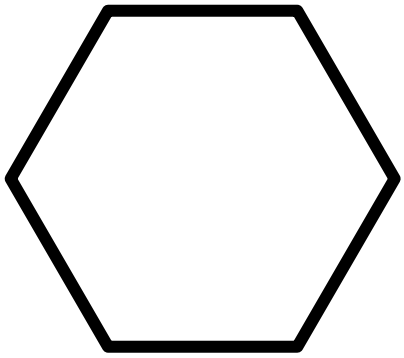

I used ____ shapes.

This work is derived from Eureka Math ™ and licensed by Great Minds. ©2015-Great Minds. eureka math.org
This file derived from GK-M6-TE-1.3.0-06.2015

This work is licensed under a Creative Commons Attribution-NonCommercial-ShareAlike 3.0 Unported License.

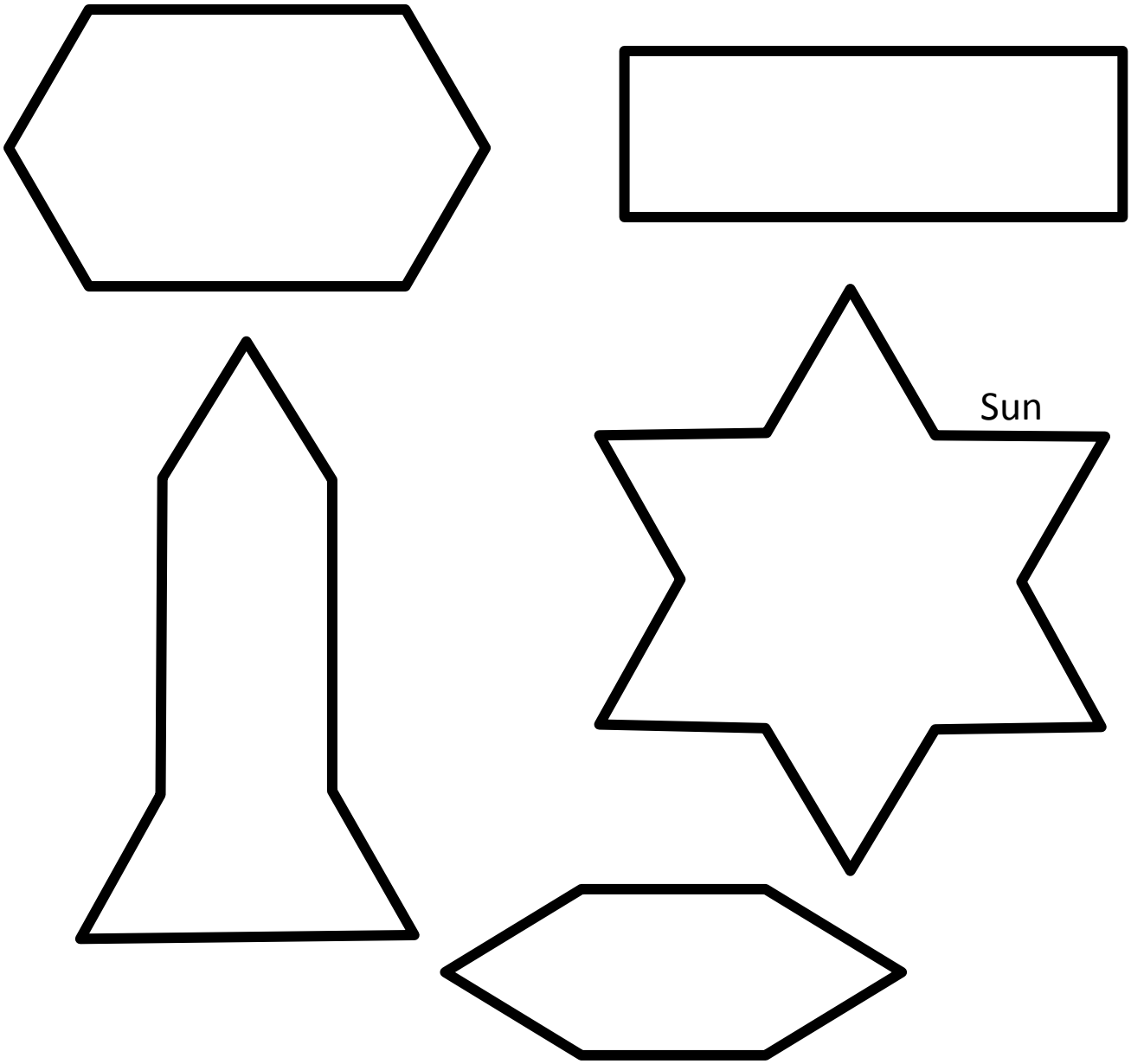

Fill in each shape with pattern blocks. Trace to show the shapes you used.

How many different ways can you cover the sun picture with pattern blocks?

This work is derived from Eureka Math ™ and licensed by Great Minds. ©2015-Great Minds. eureka math.org
This file derived from GK-M6-TE-1.3.0-06.2015
This work is licensed under a Creative Commons Attribution-NonCommercial-ShareAlike 3.0 Unported License.