Name _____ Date _____

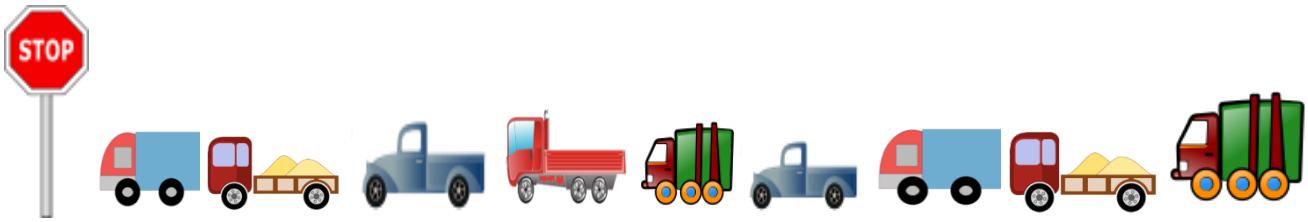

Circle the 2nd truck from the stop sign. Draw a square around the 5th truck. Draw an X on the 9th truck.

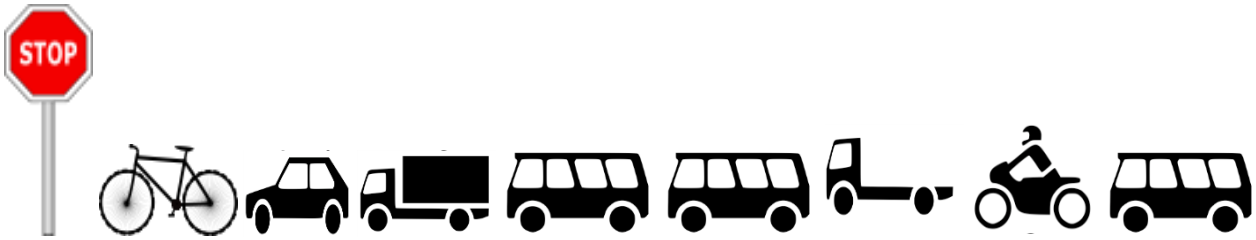

Draw a triangle around the 4th vehicle from the stop sign. Draw a circle around the 1st vehicle. Draw a square around the 6th vehicle.

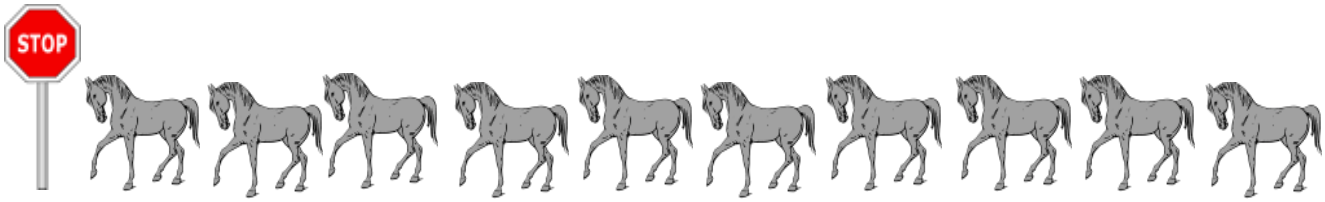

Put an X on the 10th horse from the stop sign. Draw a triangle around the 7th horse. Draw a circle around the 3rd horse. Draw a square around the 8th horse.

This work is derived from Eureka Math ™ and licensed by Great Minds. ©2015-Great Minds. eureka math.org
This file derived from GK-M6-TE-1.3.0-06.2015
This work is licensed under a Creative Commons Attribution-NonCommercial-ShareAlike 3.0 Unported License.

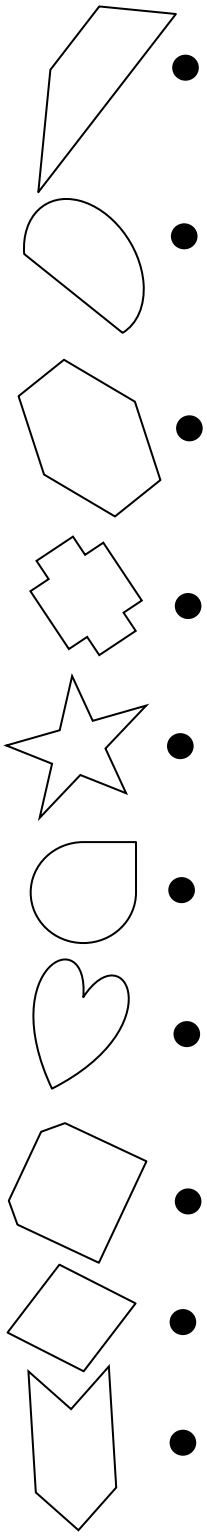

Draw a line from the shape to the correct ordinal number, starting at the top.

9th ninth
4th fourth
6th sixth
1st first
7th seventh
3rd third
10th tenth
5th fifth
8th eighth
2nd second

This work is derived from Eureka Math ™ and licensed by Great Minds. ©2015-Great Minds. eureka math.org
This file derived from GK-M6-TE-1.3.0-06.2015
This work is licensed under a Creative Commons Attribution-NonCommercial-ShareAlike 3.0 Unported License.

Name _____ Date _____

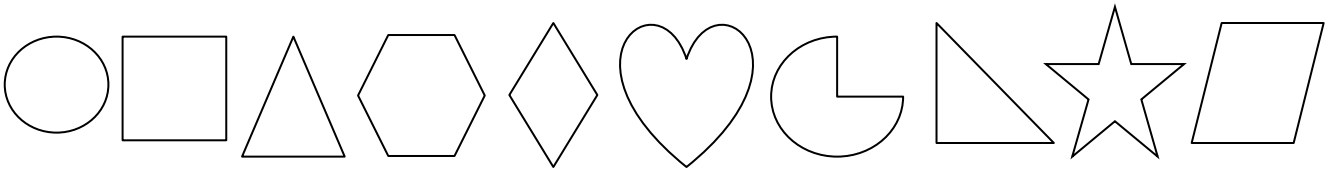

Listen to the directions. Start at the circle when counting.

Color the 5th shape red.

Color the 2nd shape green.

Color the 10th shape yellow.

Color the 7th shape blue.

Color the 1st shape pink.

Color the 8th shape orange.

This work is derived from Eureka Math ™ and licensed by Great Minds. ©2015-Great Minds. eureka math.org
This file derived from GK-M6-TE-1.3.0-06.2015
This work is licensed under a Creative Commons Attribution-NonCommercial-ShareAlike 3.0 Unported License.