Name _____ Date _____

The ducks found some tasty fish to eat in the boxes!
Count up on the number path.

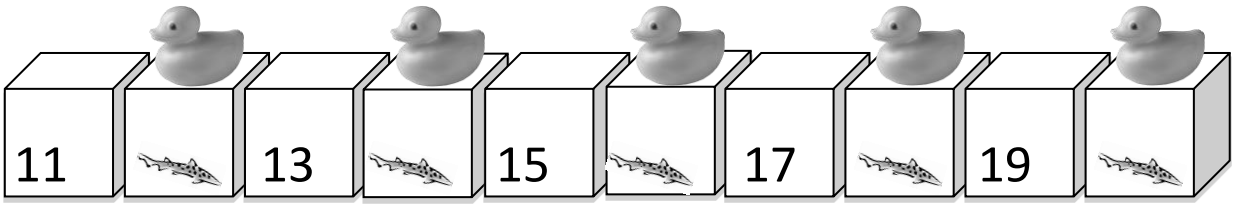

Write the missing numbers for the boxes that have a duck on top.

_____ _____ _____ _____ _____

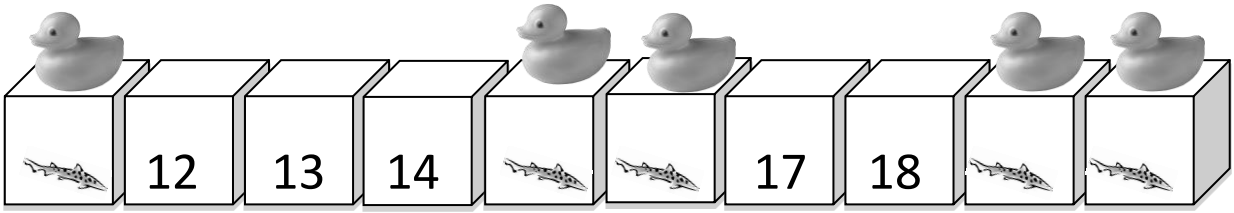

Write the missing numbers for the boxes that have a duck on top.

_____ _____ _____ _____ _____

This work is derived from Eureka Math ™ and licensed by Great Minds. ©2015-Great Minds. eureka math.org
This file derived from GK-M5-TE-1.3.0-06.2015
This work is licensed under a Creative Commons Attribution-NonCommercial-ShareAlike 3.0 Unported License.

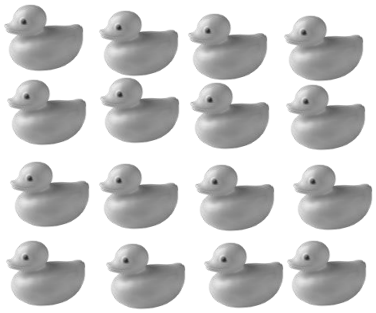

How many ducks do you count?

_____ _____

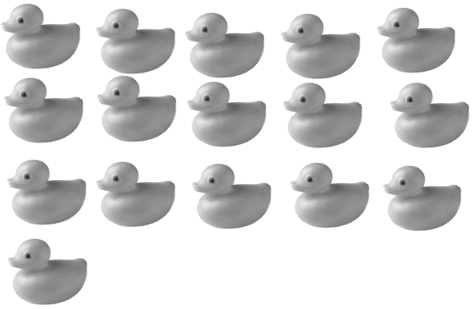

In the space below, draw 15 circles in rows.

In the space below, draw 12 squares in rows.

This work is derived from Eureka Math ™ and licensed by Great Minds. ©2015-Great Minds. eureka math.org
This file derived from GK-M5-TE-1.3.0-06.2015
This work is licensed under a Creative Commons Attribution-NonCommercial-ShareAlike 3.0 Unported License.