Name _____ Date _____

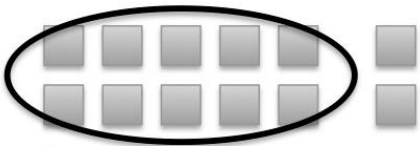

I have 10 ones and 2 ones.

Count and circle 10 things. Tell how many there are in two parts, 10 ones and some more ones.

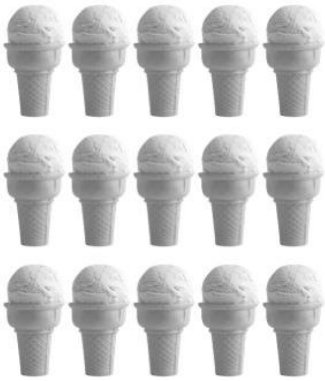

I have 10 ones and ___ ones.

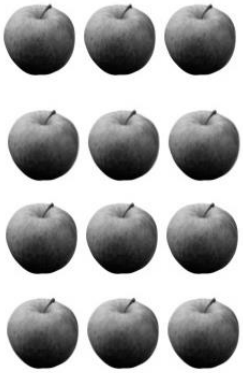

I have ___ ones and ___ ones.

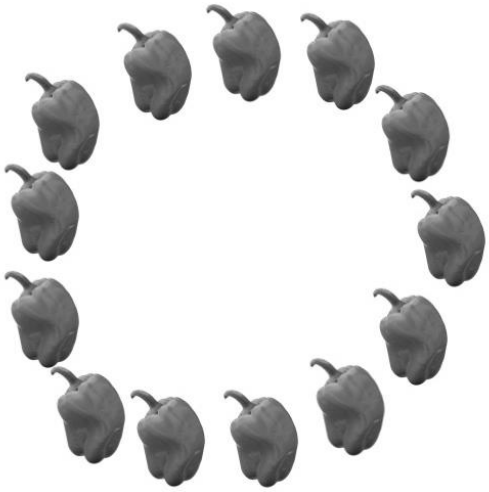

I have ___ ones and ___ ones.

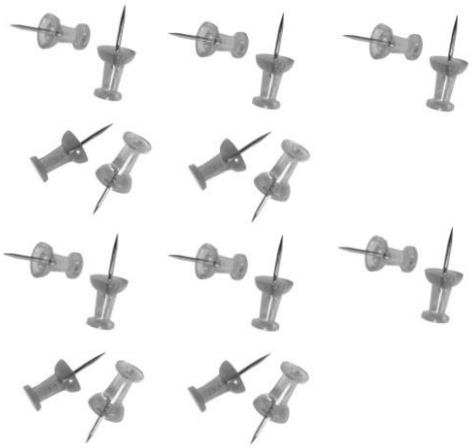

I have ___ ones and ___ ones.

This work is derived from Eureka Math ™ and licensed by Great Minds. ©2015-Great Minds. eureka math.org
This file derived from GK-M5-TE-1.3.0-06.2015
This work is licensed under a Creative Commons Attribution-NonCommercial-ShareAlike 3.0 Unported License.

Draw your picture to match the words. Circle 10 ones.

I have 10 ones and 3 ones:

I have 10 ones and 8 ones:

This work is derived from Eureka Math ™ and licensed by Great Minds. ©2015-Great Minds. eureka math.org
This file derived from GK-M5-TE-1.3.0-06.2015

This work is licensed under a Creative Commons Attribution-NonCommercial-ShareAlike 3.0 Unported License.